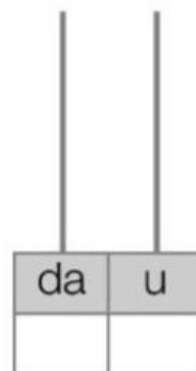

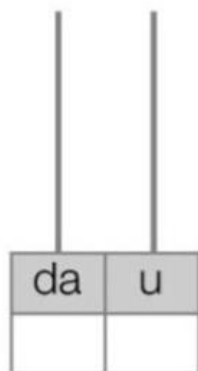
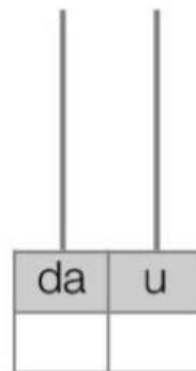
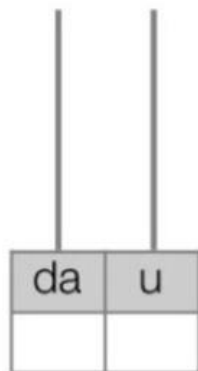

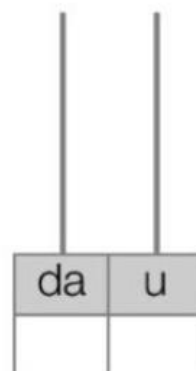
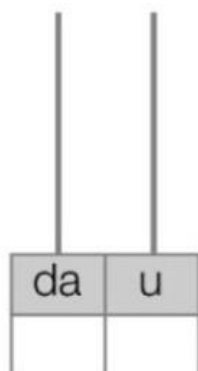

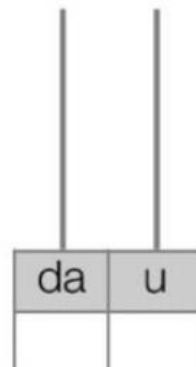

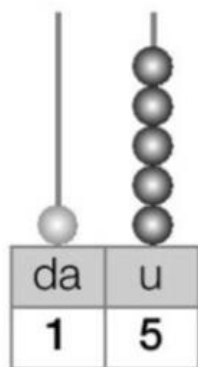
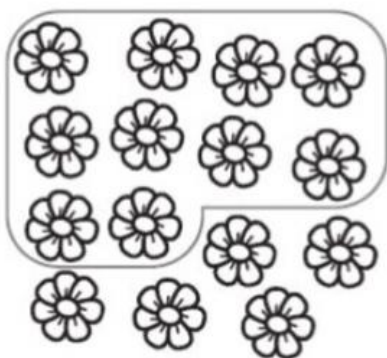
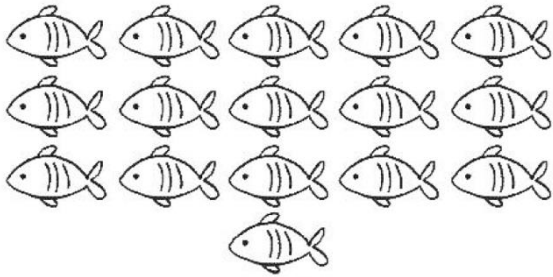


● Conta gli oggetti, raggruppa per dieci e registra il numero sull'abaco.




1. FORMA GRUPPI DA 10 E SCRIVI IL NUMERO.



○

da	u
—	—



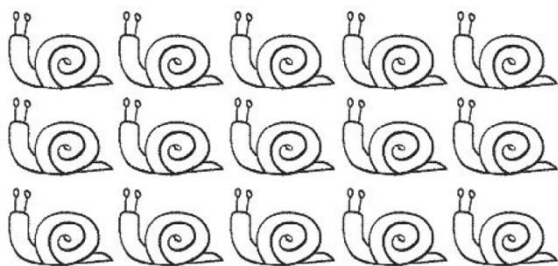
○

da	u
—	—




○

da	u
—	—



○

da	u
—	—



○

da	u
—	—

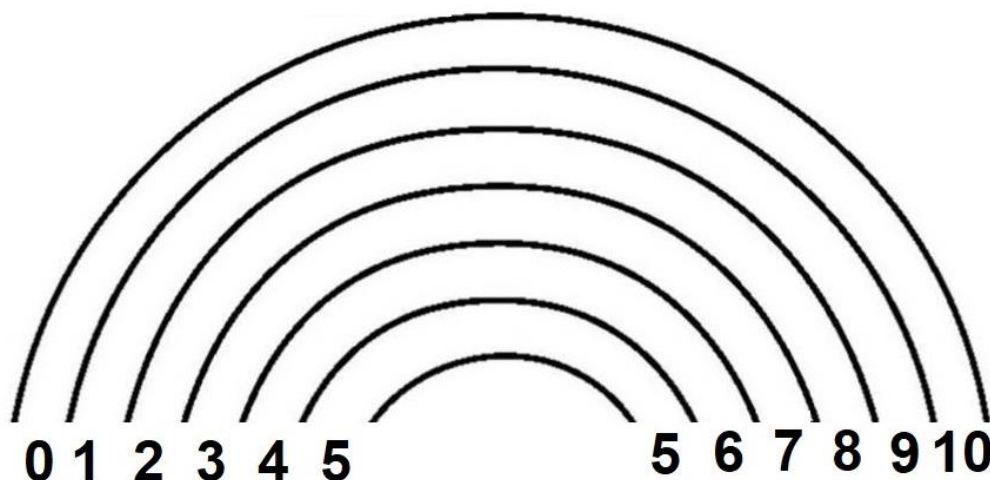
SCOMPOSIZIONI

Trasforma i numeri in cifre e incolonnali nella tabella scomponendoli in da e u. Che addizione ti viene in mente?

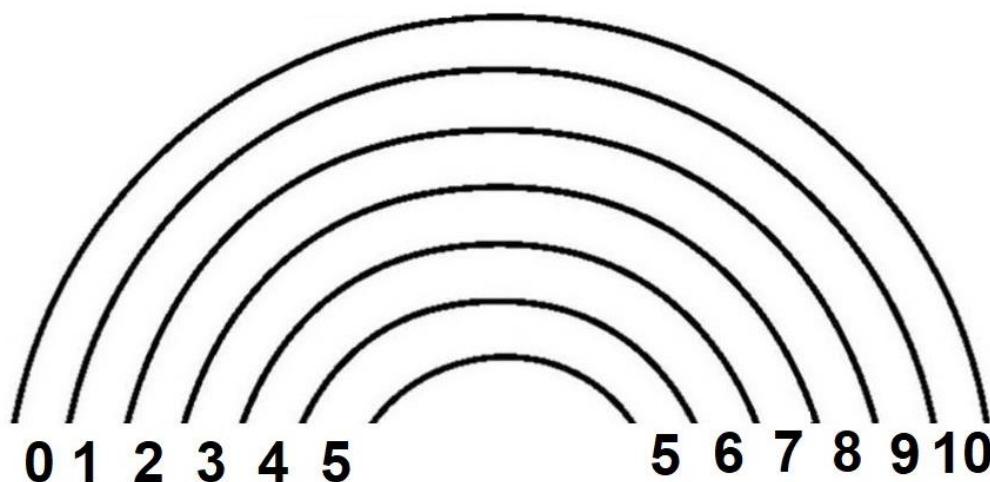
	da	u	
diciotto			$10 + 8 = 18$
uno			$0 + 1 = 1$
nove			
venti			
diciannove			
undici			
quattordici			
due			
dieci			
sei			
quindici			
tredici			
cinque			
dodici			
sedici			
diciassette			
otto			



L' ARCOBALENO degli AMICI del 10



L' ARCOBALENO degli AMICI del 10



L' ARCOBALENO degli AMICI del 10

